Adding two amounts together

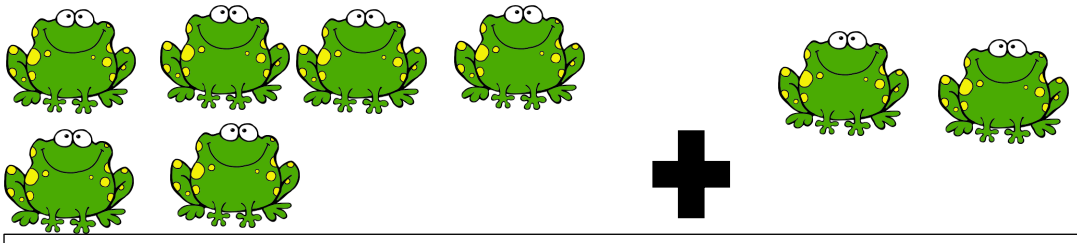

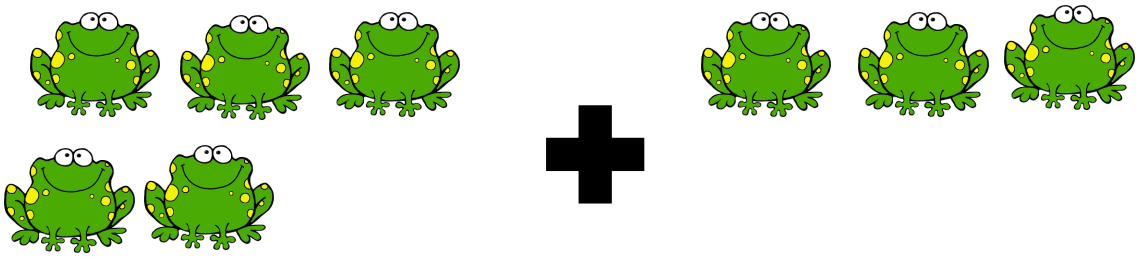

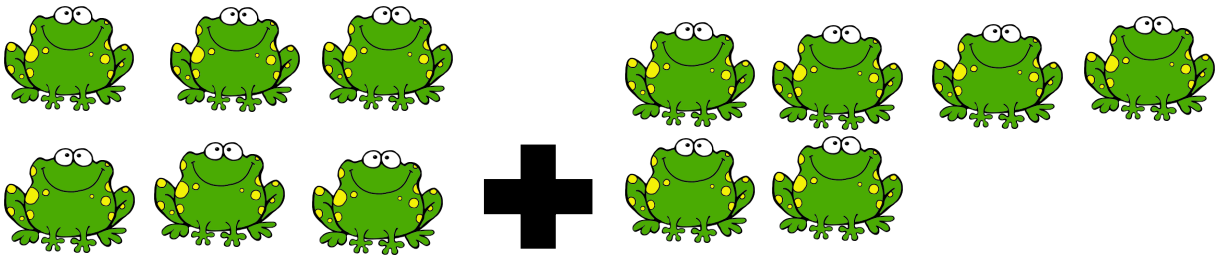

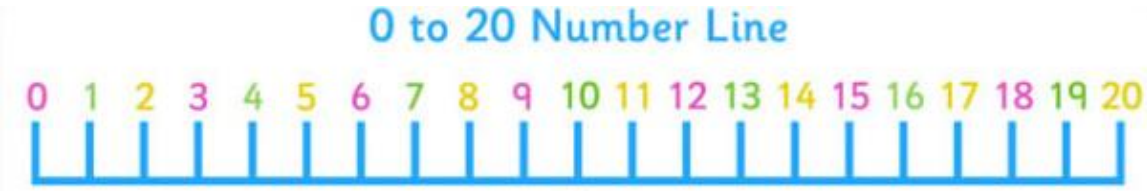

Can you write the number sentences to go with these frogs?