WB: Monday 18th January 2020

LI: Can I write the corresponding sum to a word problem and find the answer?

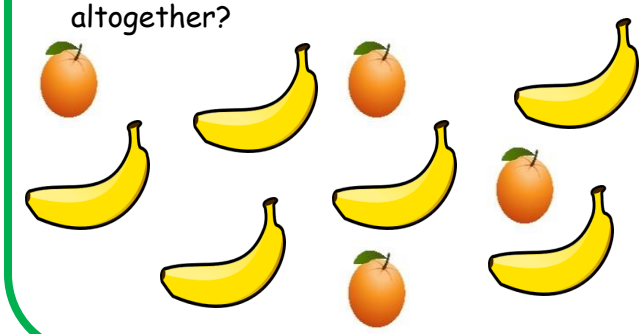

If you had 6 bananas and 4 oranges, how many pieces of fruit would you have altogether?

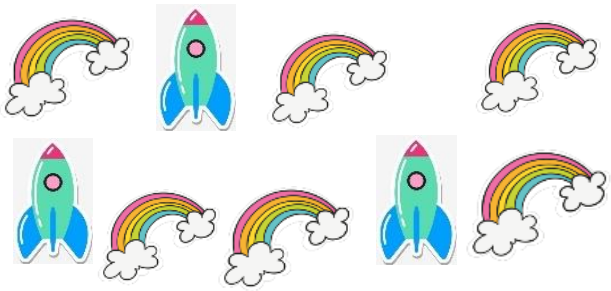

If you have 7 rainbow stickers and 3 rocket stickers, how many do you have in total?

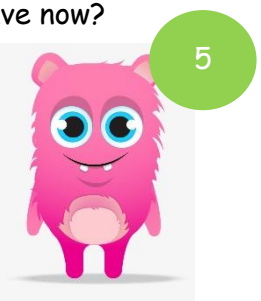

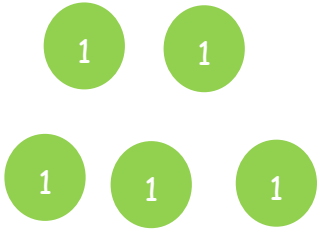

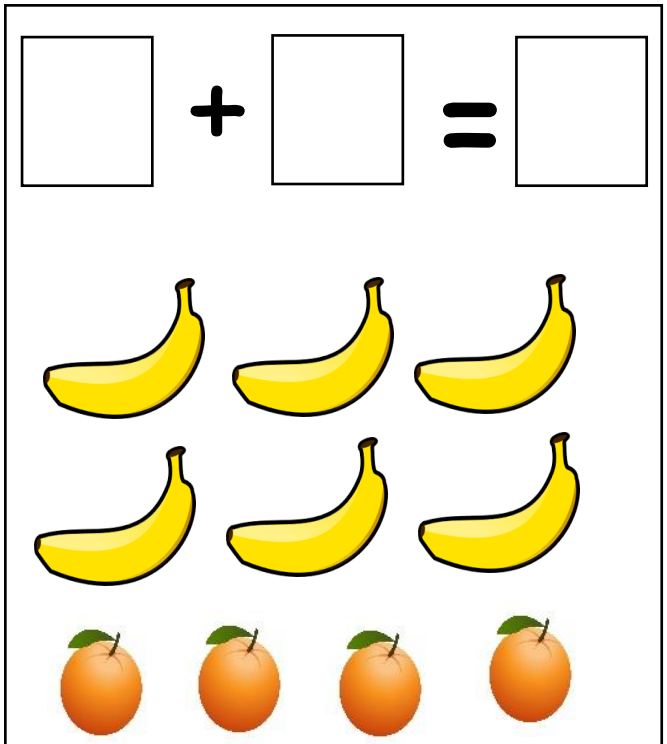

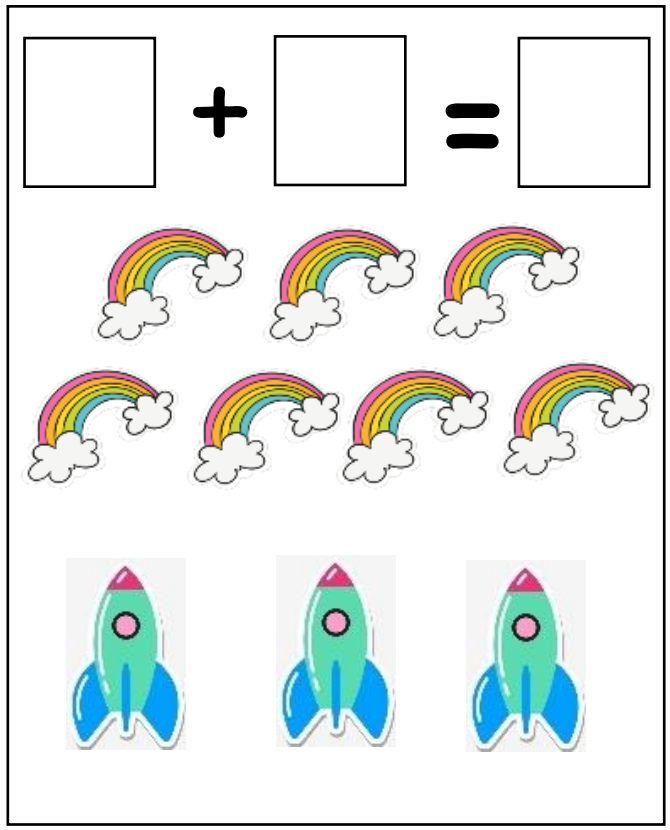

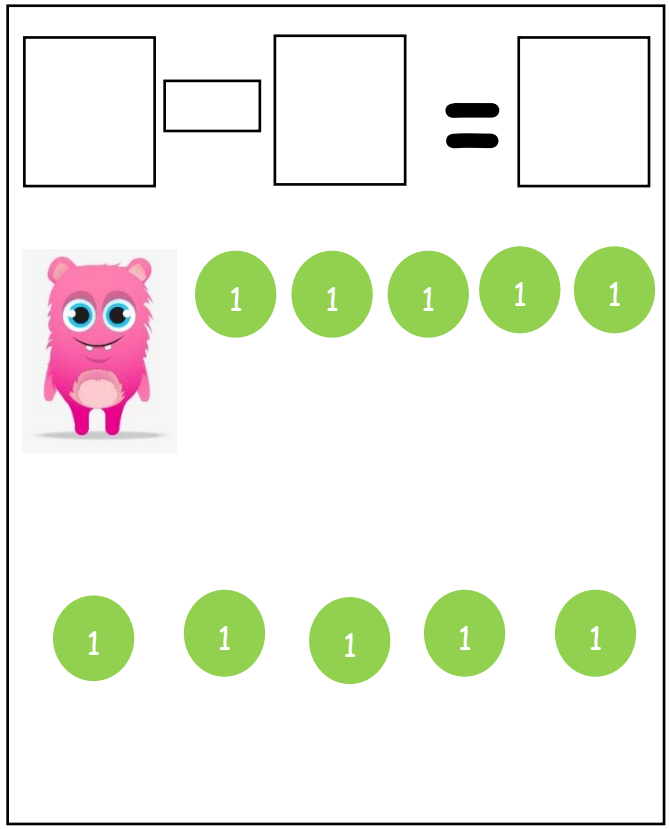

If you have 5 dojo points and your teacher gives you 5 more, how many dojo points do you have now?