LI Can I tell time on an analogue clock? **Date_____**

Use these clock faces to show the time

Five minutes past four	Twenty minutes past six	Twenty five minutes past nine
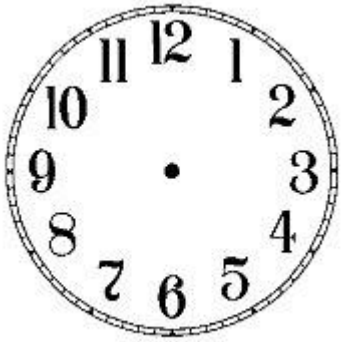	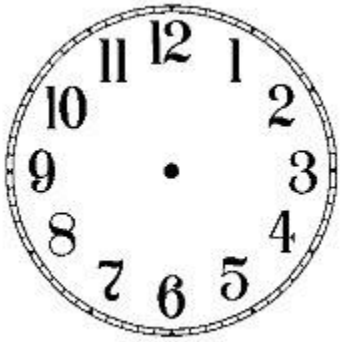	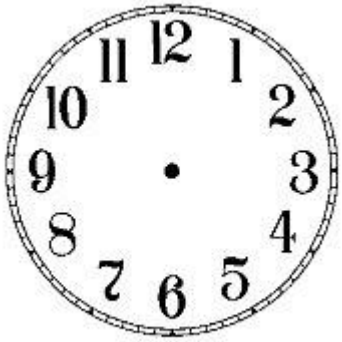

Forty five minutes past eleven	Fifty minutes past two	Twenty minutes to ten
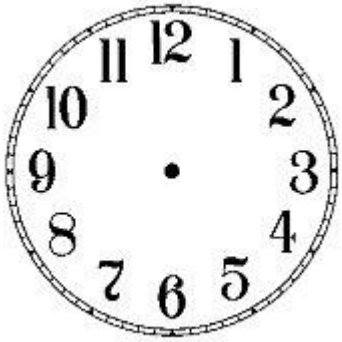	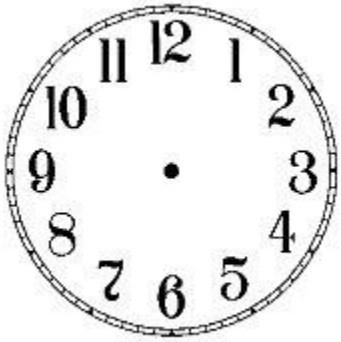	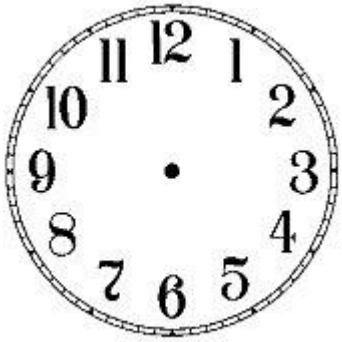

A quarter to four	A quarter past seven	Ten minutes to three
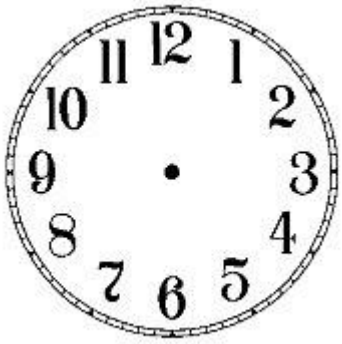	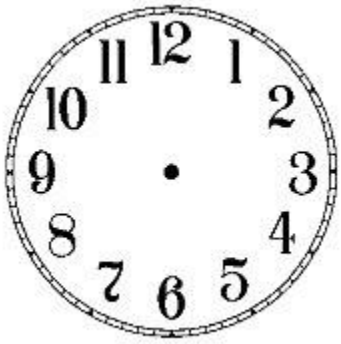	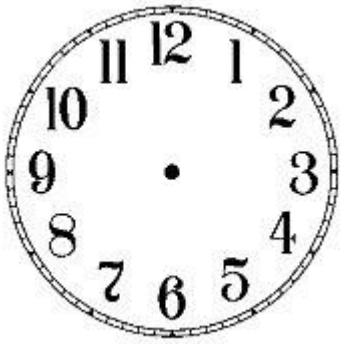

1. The time now is five past four. What will the time be in two hours?
2. The time now is ten minutes to six. What will the time be in four hours?
3. The time now is ten minutes to ten. What will the time be in three hours?