LI: Can I tell the time on an analogue clock? **Date**

Name…….

Quarter past 10	Quarter to 11	Half past 7

Quarter past 3	Half past 8	Quarter to 10

Five minutes past 7	Twenty minutes to 12	Twenty-five minutes past 4

Twenty five minutes to 7	A quarter to 2	Five minutes to 1